Homework: Week 5 - 9th October 2020

English

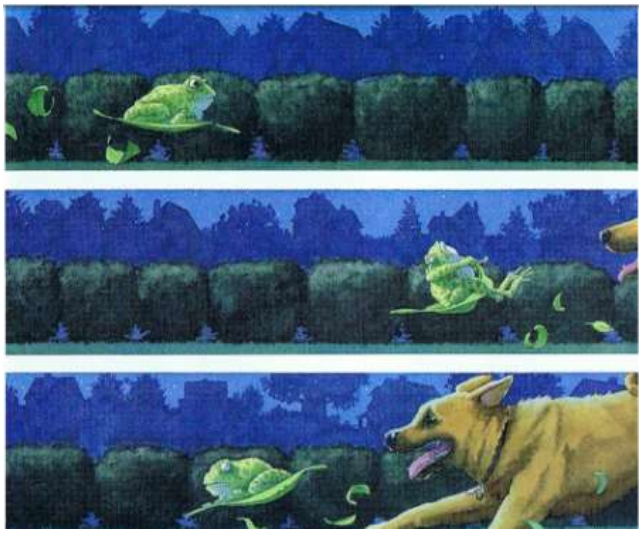

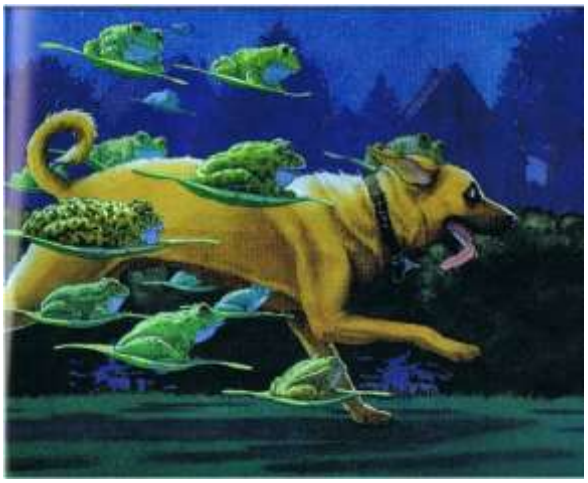

Explain what is happening from the dog's point of view. Use the questions below to help you:

- When does the dog go out?
- Where was he going?
- What did he see?
- How does he feel when the other frogs arrive?
- What is he thinking about?
- Why did he run away?
- What sounds might he hear?

Spellings

	Copy	Cover	Check
automobile			
autograph			
autocue			
autobiography			
automatic			
autopilot			

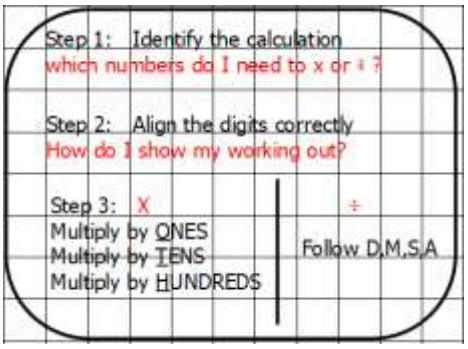

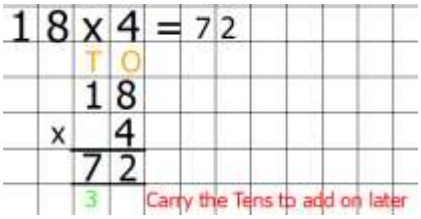

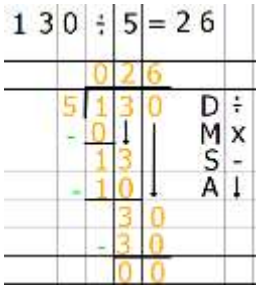

Maths –Word problems

A	B	C
There are 3 cakes in a box. How many cakes are there in 9 boxes? X = Jessie buys 40 water balloons and shares them with 5 friends. How many water balloons does each friend get? D.M.S.A Pens cost 49p each. Peggy buys five pens. How much does she pay? A family of 4 go to the cinema. A cinema ticket costs £12 each. How much money did the family spend altogether? On Kieran's birthday, his mum bought six large pizzas for £36. What was the price of one pizza?	How many days are there in 52 weeks? T O ___. X __. The bakery made 366g of pizza dough. This was separated to make six pizzas. How much dough is used for each pizza? D.M.S.A One jar of mayonnaise holds 325 ml. How much is there in six jars? There are 90 pupils in each year group. There are four year groups in key stage 2. How many pupils are there in total? Five nights at hotel costs £345. How much does it cost for one night?	2397 people entered the marathon. They paid £7 each. How much money was paid altogether? Th H T O _____. X __. There was 1375ml of water in the swimming pool. To fill the pool, staff emptied the tank 11 times. How much water was poured out of the tank each time? D.M.S.A A plane flies 9042 miles every day. How far does it fly in a week? Last week, year four ran a minimum of 5 laps during their daily mile. Each lap of the playground measures 116.6m. What was the minimum length ran in total? Keisha saved £2304 in nine days. How much money did she save each day?

urban: a very developed area surrounding a city

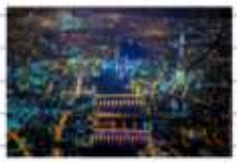

rural: a geographic area that is located outside of cities and towns

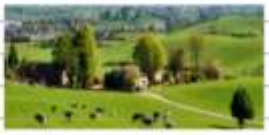

WALT understand land use.

Task: You are going to write three paragraphs explaining the similarities and differences between an urban and rural area.

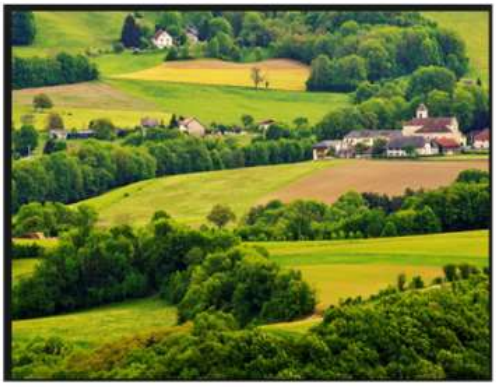

Rural

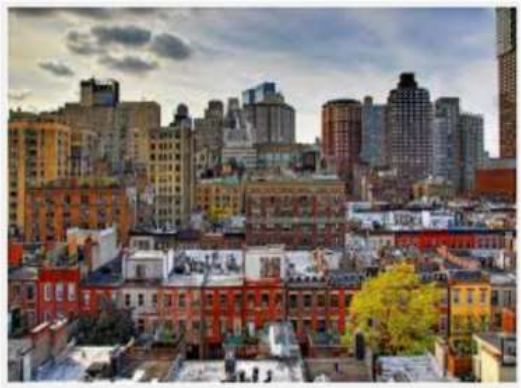

Urban

Topic – Geography (catch up)