Year 4 Homework: Week 3 - 20.11.2020

English : How to Train Your Dragon

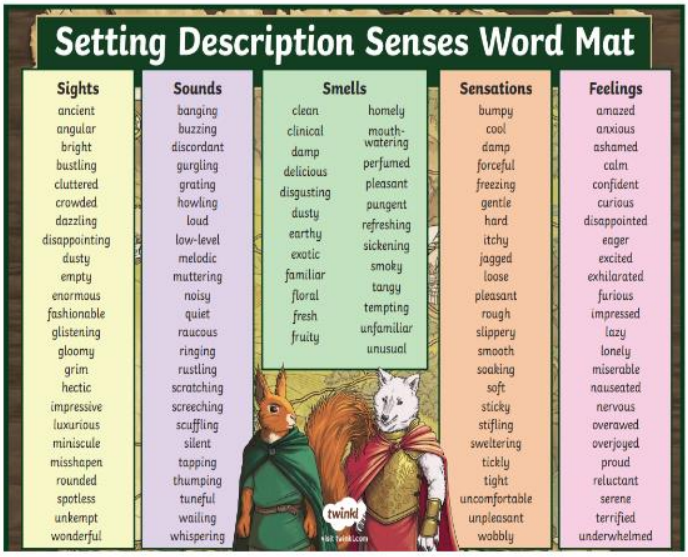

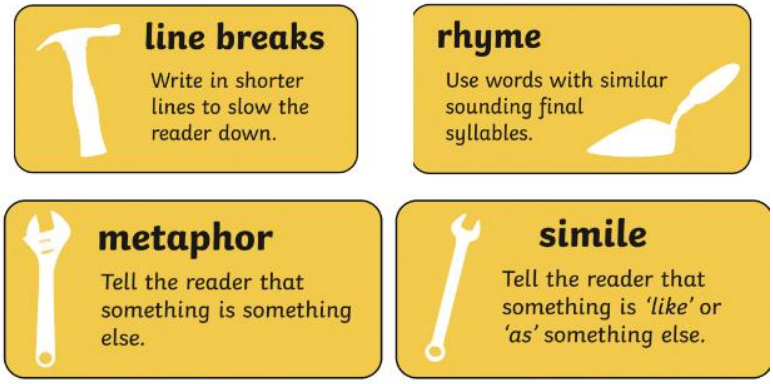

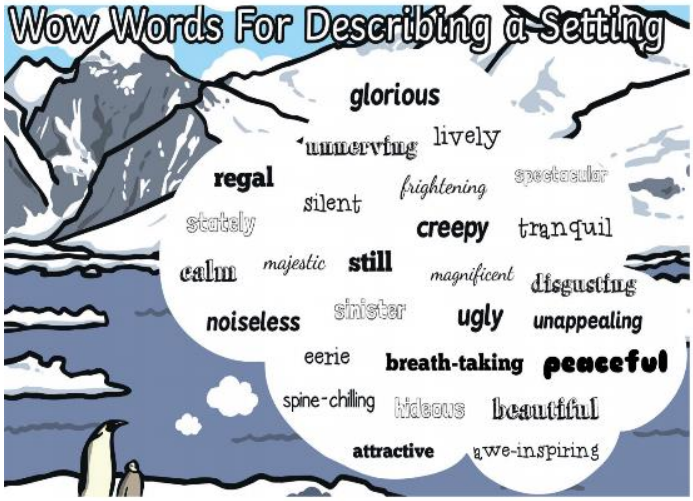

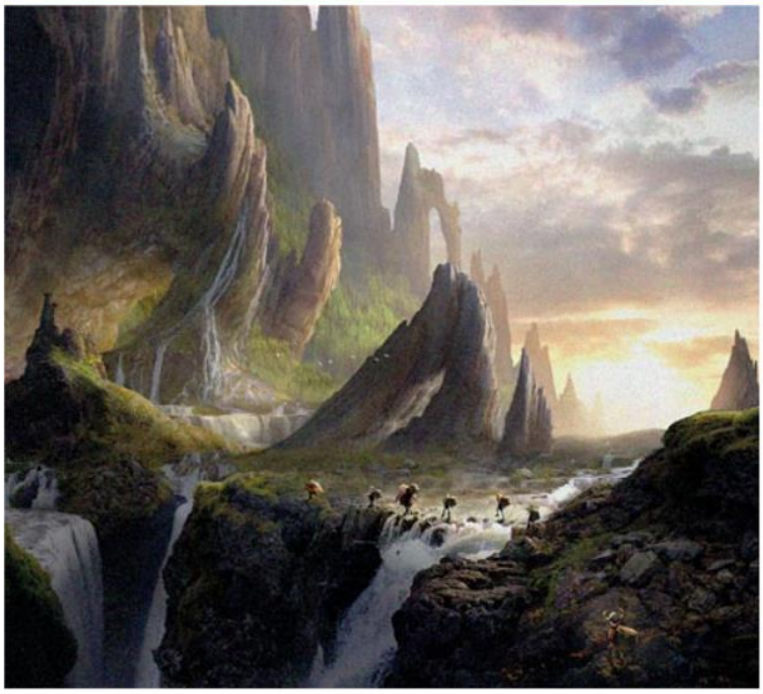

Create a Poem to describe the boys' journey up the mountain.

Use the poetic techniques and adjectives to help you.

Spellings

	Copy	Cover	Check
intergalactic			
international			
interact			
intermediate			
interlock			
intercept			
interview			
interfere			

Maths : co-ordinates

Co-ordinates are written in brackets.

The x co-ordinate always comes first.

Think! Along the corridor and up the stairs.

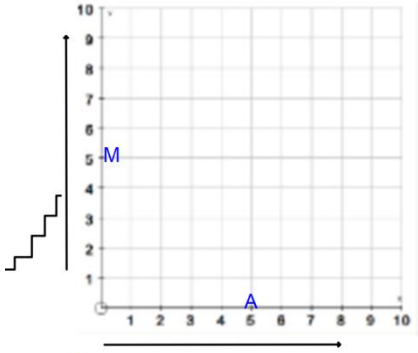

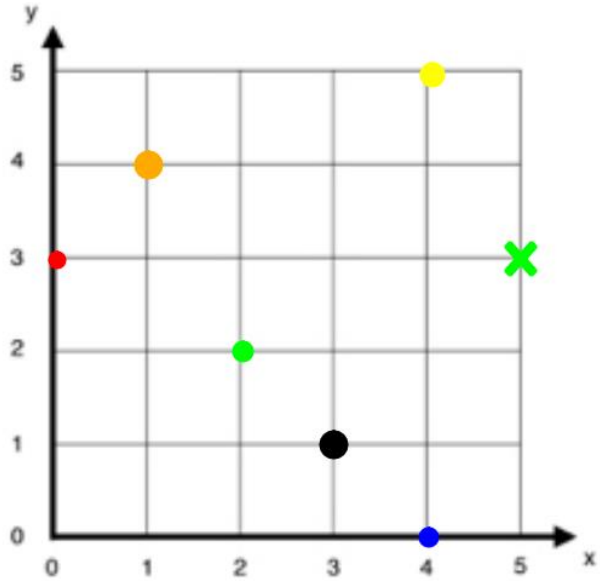

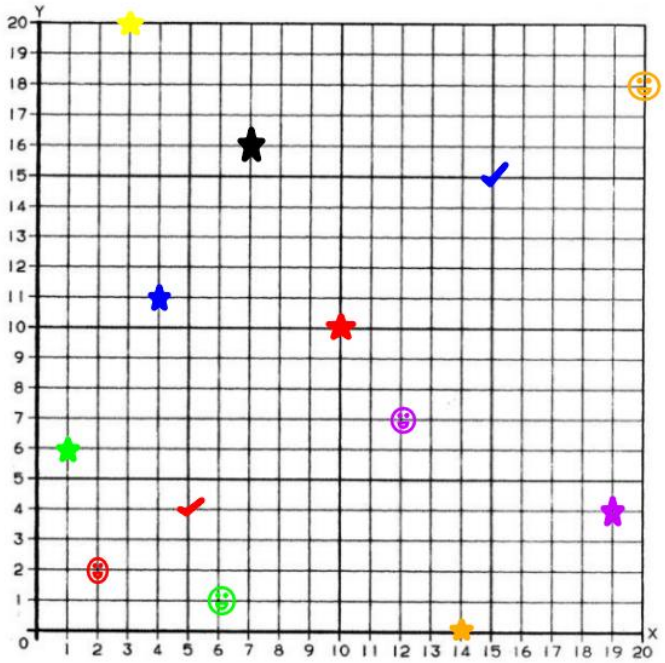

The co-ordinate of point A = (5,0)

The co-ordinate of point M = (0,5)

A

What colour circle is at the following co-ordinates:

1. (3,1) =

2. (4,5) =

3. (0,3) =

Write the co-ordinates for the following circles:

● =

● =

● =

Where is the X located on the grid?

Challenge: Start at the Black circle, move up 2 spaces then move backwards 3 spaces. Which colour circle have you landed on?

B

Write the co-ordinates for the smiley faces on the grid.

☺ =

☺ =

☺ =

☺ =

What colour are the stars at the following co-ordinates:

1. (1,6) =

3. (19,4) =

2. (4,11) =

4. (10,10) =

Move each Smiley face forward 4 spaces. Write the new position using co-ordinates.

☺ = ☺ = ☺ =

Challenge: Where would the orange smiley face end up?

C

Using the grid to 20, can you identify the objects at the following co-ordinates:

1. (12,7) =

2. (7,16) =

3. (14,0) =

4. (14,0) =

5. (15, 15) =

6. (20,18) =

Write the co-ordinates for the following objects:

☺ =

✓ =

★ =

☺ =

Write the directions to show the movement of these stars:

★ to ★

★ to ★

Challenge: Using your age and the month you were born, where would you be positioned on the grid? (,)

Topic : R.E

We have been looking at how people influence our lives. Think about the type of person you are and who has influenced you to be this way.

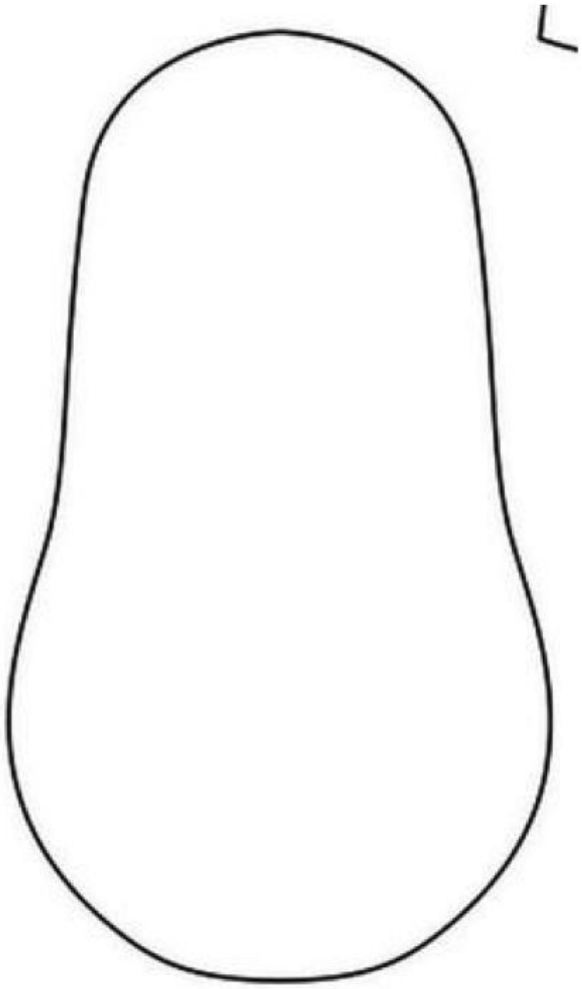

Draw a picture of yourself and label it with all the people who influence you.

Write 3 - 6 sentences to explain how these influences affect your life.